ORGANIC NOMENCLATURE C

What are structural isomers? .....

.....

.....

Draw and name the isomers of **pent-2-ene** as required below:

Type of isomer	Displayed formula	Skeletal formula	Name
one functional group isomer	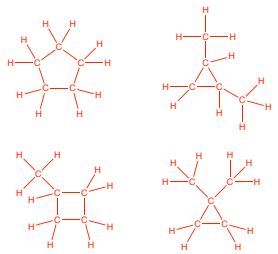	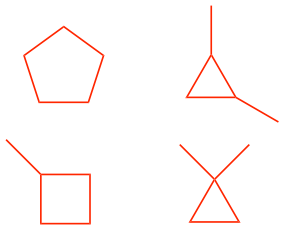	**cyclopentane** **methylcyclobutane** **1,1-dimethylcyclopropane** **1,2-dimethylcyclopropane**
one chain isomer	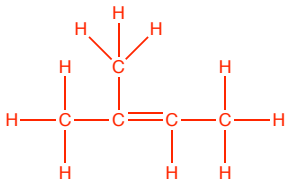	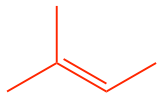	**methylbut-2-ene**
one position isomer	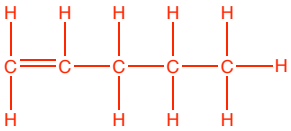	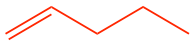	**pent-1-ene**